WERRIBEE
FOOTBALL CLUB

AT HOME

LEARNING PACK

COMMUNITY · DRIVEN · CARE

CDC VICTORIA PACIFIC werribee
IT'S WHERE I'M GOING

Our Lady of the Southern Cross Primary School

"where every child is valued"

WERRIBEE
FOOTBALL CLUB

The Werribee Football Club has partnered with Our Lady of the Southern Cross Primary School, Manor Lakes to create a learning pack for students schooling from home during 2020.

Filled with fun games, skills & drills, these activities will help keep you moving at home!

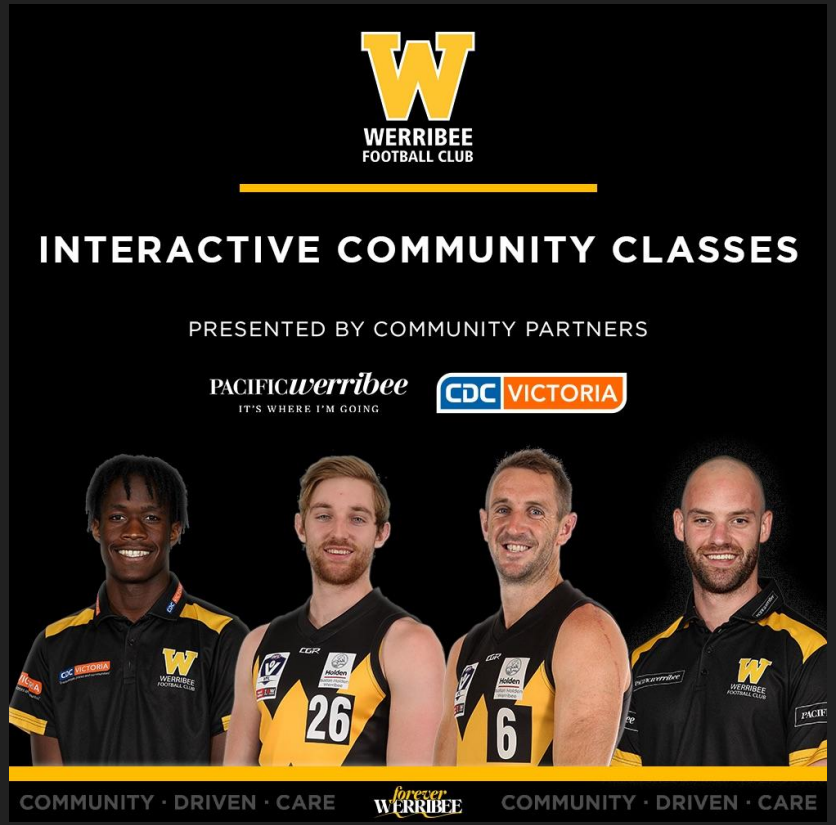

InterACTIVE Community Classes

The Werribee Football Club has created online football clinics for you while you are at home during remote learning. Join Michael, Mar, Hamish & mates as they take you through games & drills to help you develop your footy skills.

If you don't have a footy at home, don't worry! Any ball will do, Michael Barlow will even show you how to join in with a pillow!

The following slide has a link for each session to be completed at home.

REMEMBER

1 Goal = 6 Points

1 Behind = 1 Point

WERRIBEE FOOTBALL CLUB

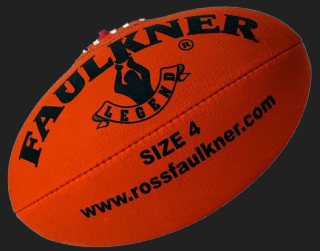

Click on each session to go to the YouTube InterActive Community Class created for you to complete at home.

Session	Question	Answer	Completed
Session 1	If Werribee kicks 13.10 to Williamstown 10.9, who is winning and by how much?		
Session 2	In AFL football, what are the two colours of the balls that are used?		
Session 3	The stadium in Melbourne is called the MCG, what does MCG stand for?		
Session 4	What was your favourite session, and why?		

Werribee Footy Crossword

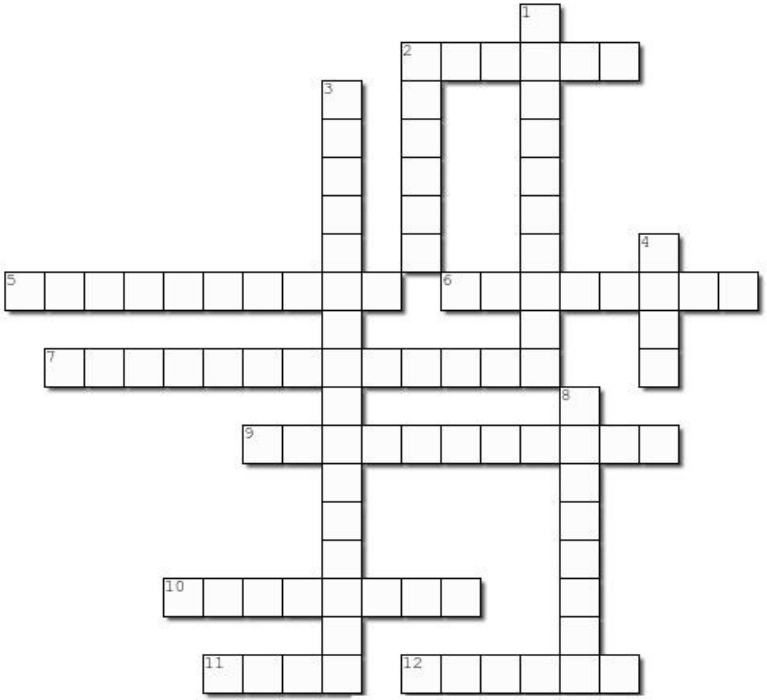

Across

2. Another name for a point is
5. The number of players listed in a football team
6. Passing the ball with your hands
7. A game of football is played over the course of
9. The position of the players who start in the middle of the ground
10. The position of a player who will most likely kick a goal
11. Passing the ball by foot
12. What is the mascot of the Werribee Football Club?

Down

1. A goal is worth
2. When running with the football you must not forget to
3. The Werribee colours
4. If my team mate kicks it and I catch it
8. The position of a player who must stop the other team from scoring

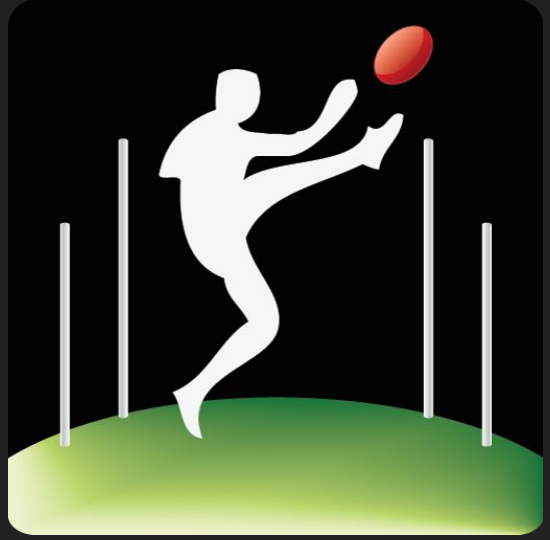

Can you complete the Werribee Football Club Crossword Puzzle?

forever WERRIBEE

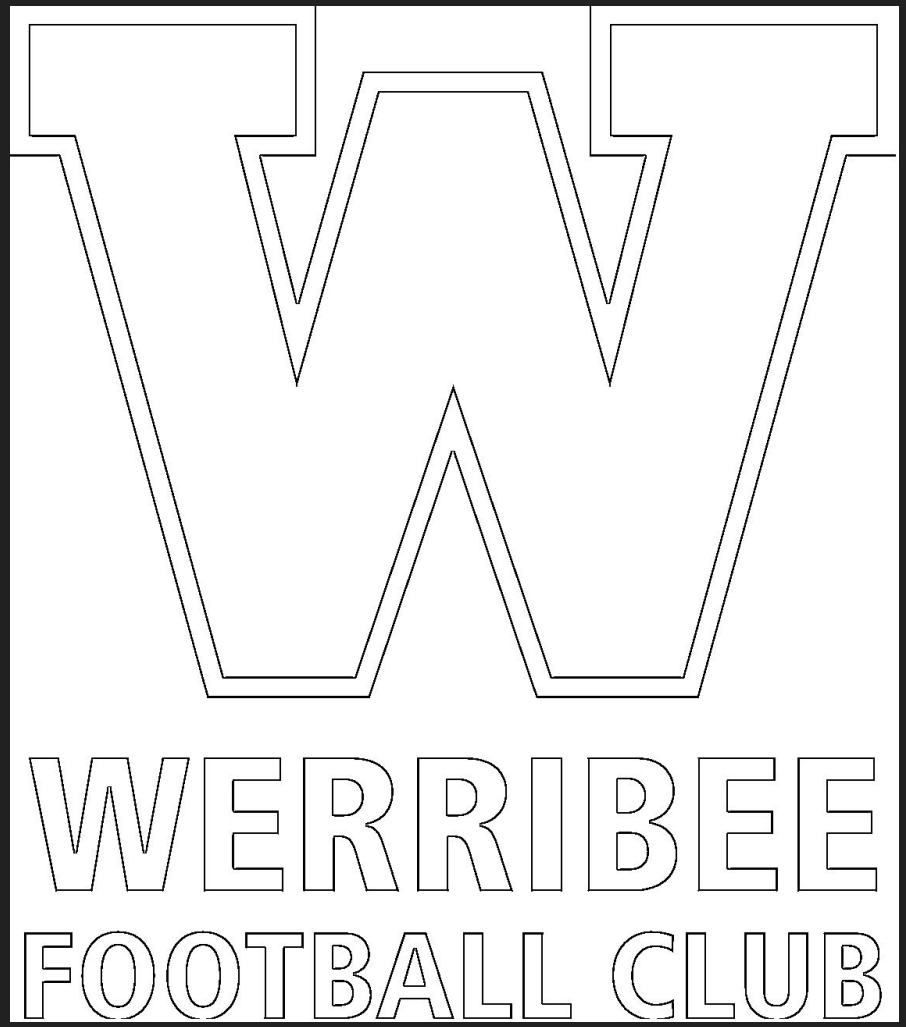

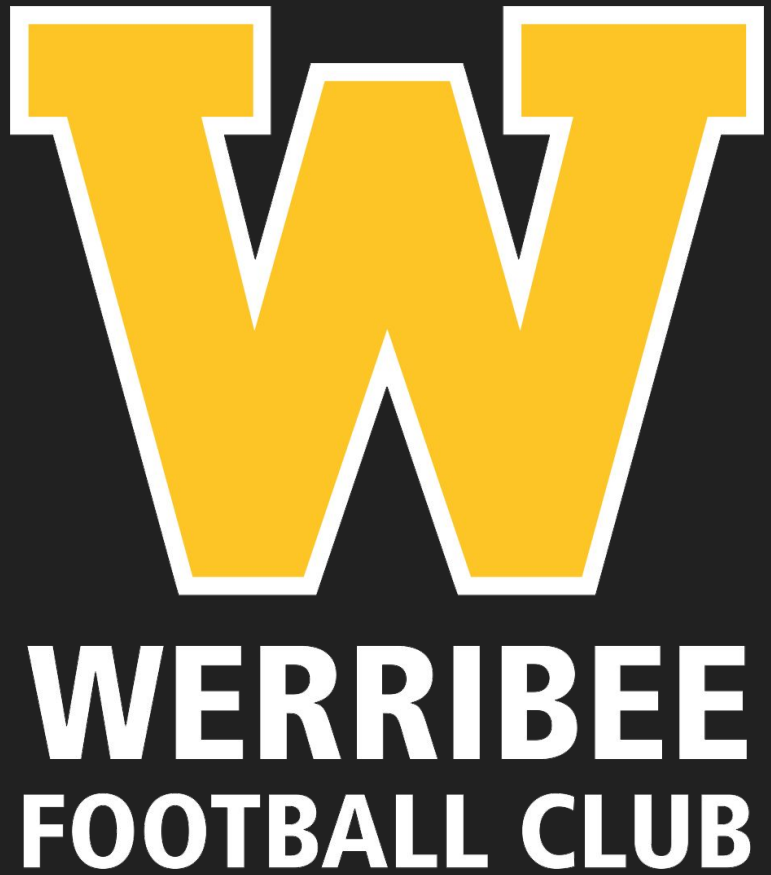

Colour in the logo using your own colour design!

Calculate the Score!

The footy was on again on the weekend, can you work out the score for each game?

1. How many points is one goal worth?..... How many points is one behind worth?.....

2. When looking at the score, which number is written first?.....

3. What is the score difference between Werribee v Coburg? Who won?
   Werribee 15.12 = ….. Coburg 16. …. = 101

4. Werribee scored 3 goals and 7 points in the first half against Geelong, in the second half they scored 11 goals and 15 points. What is the final score for Werribee?

5. FInd out the missing number to each score:
   A. 12.4 = …… B. 7. ……. = 50 C. ……. .10 = 70 D. 3.5 = …….

Werribee FC Wordsearch

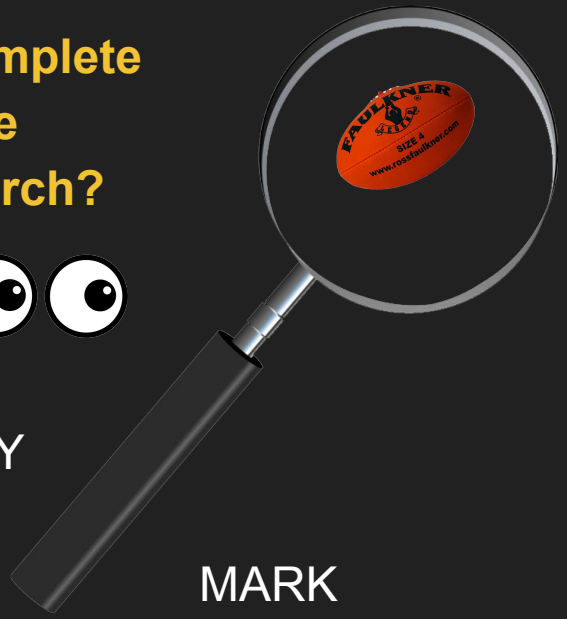

N	D	W	P	J	B	A	P	L	C	E	S	K	L	D	N	A	K	Y	P
E	J	B	M	J	I	T	H	D	O	R	C	G	M	K	L	V	I	K	V
V	Y	K	P	P	Y	A	W	C	Q	A	U	U	G	N	E	U	C	D	R
I	O	Y	M	Q	N	J	D	M	L	C	P	E	Y	T	C	W	K	K	W
R	E	U	M	D	H	J	Q	B	R	M	B	F	F	H	J	Z	Y	F	S
D	J	A	B	S	H	G	G	W	N	T	P	R	V	W	J	G	T	O	Y
N	D	A	X	P	T	F	W	R	X	S	P	A	Q	P	X	M	H	Q	Y
A	L	F	Q	C	Q	K	J	H	W	G	L	L	L	R	X	B	C	N	E
L	P	O	I	N	T	F	V	X	M	X	D	I	I	F	U	O	E	J	S
B	M	K	Y	L	B	N	I	N	N	L	X	C	B	E	X	P	K	A	X
I	F	Q	D	Q	M	O	G	S	J	A	B	B	C	Q	V	B	L	X	O
C	T	A	K	Q	Z	E	R	U	Q	Y	D	E	J	K	G	U	F	C	W
O	C	V	U	G	Y	W	W	O	R	P	H	B	V	J	O	G	Z	G	Y
M	L	U	Z	O	J	V	N	O	Z	D	P	C	X	S	O	D	A	R	D
M	F	Y	M	B	D	W	K	M	L	K	L	T	M	A	R	K	Y	B	Q
U	K	O	M	Z	J	B	C	O	V	L	H	R	L	G	U	S	Y	F	U
N	K	C	O	K	R	A	M	F	E	N	E	S	R	E	G	I	T	B	S
I	V	M	D	T	R	U	N	A	S	M	R	Y	I	H	I	S	O	P	V
T	I	S	R	E	Y	P	B	H	O	C	A	U	N	Z	W	R	N	F	S
Y	E	O	V	S	P	C	V	F	V	H	Z	G	W	V	S	X	W	U	G

Can you complete the Werribee FC wordsearch?

BLACK
CARE
COMMUNITY
DRIVEN
FOOTY
GAME
GOAL
HANDBALL
JUMP
KICK
MARK
POINT
RUN
TIGERS
YELLOW

AFL Oval Measurements

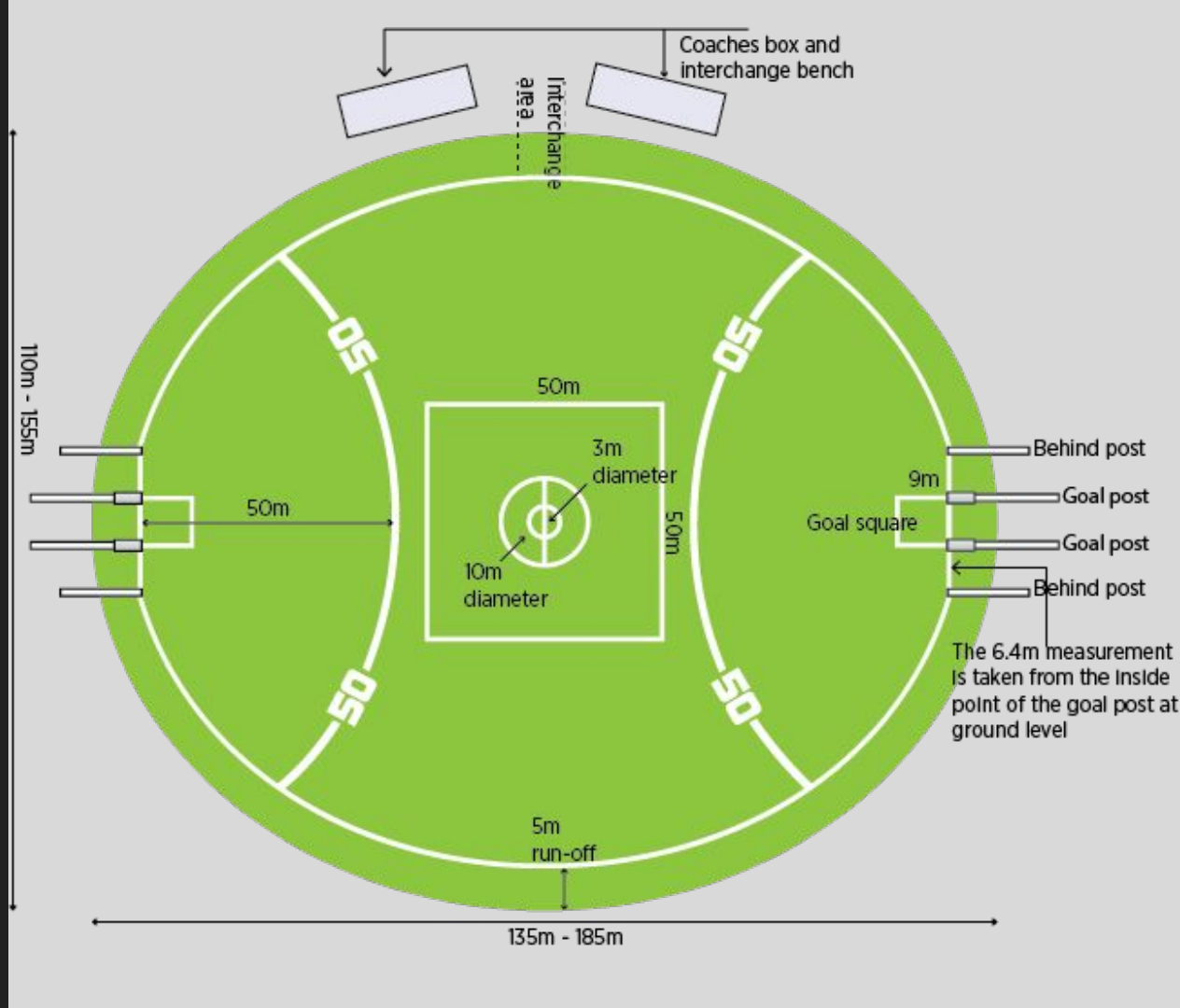

This shows the measurements of an AFL oval.
Not all ovals are the same size and can range between 135m and 185m in length and 110m and 155m in width.
Answer the questions on the following slide using this oval as a reference.

WERRIBEE FOOTBALL CLUB

Measure The Oval

Using the measurements on the previous slide, can you find the distances of each red line?

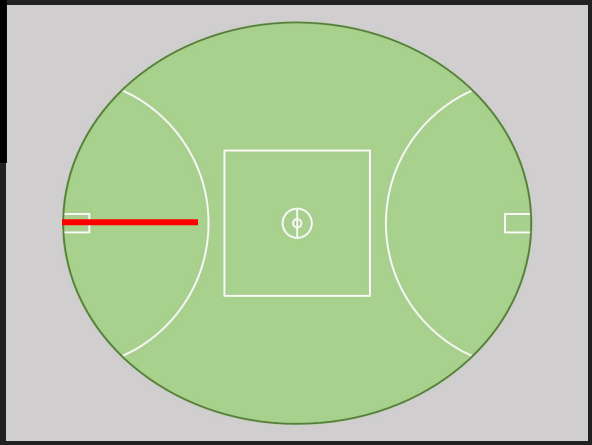

Oval 1:.....

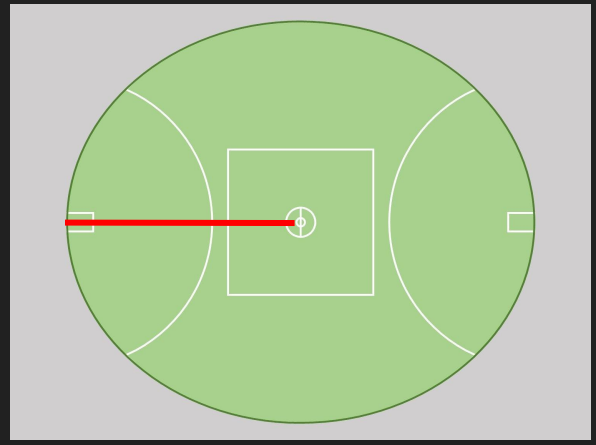

Oval 2:.....

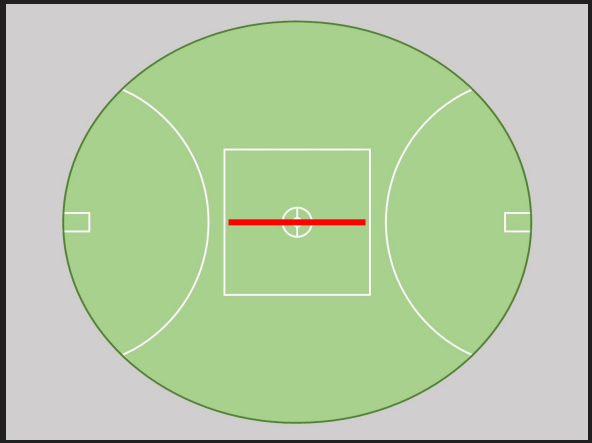

Oval 3:.....

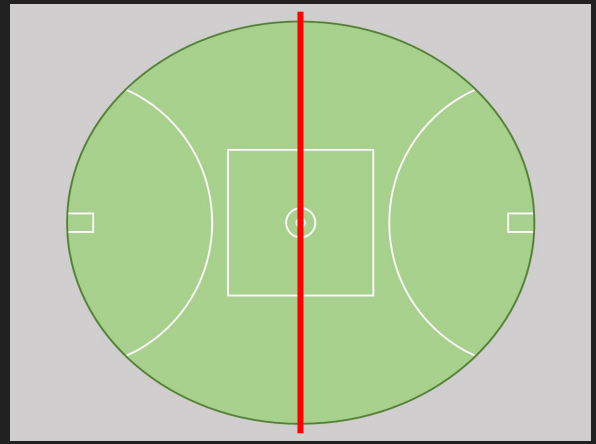

Oval 4:.....

Werribee FC Trivia Night

Let's have a quick trivia night at home! Answer the following questions, do you know the answers?

1. What is the name of Werribee's home ground? ……..
2. Where does a player go if they need a rest during the game? …….
3. How many periods of playing time are there in a football game? ……....
4. Fans of The Werribee Football Club that have chosen to join the club are called? ……..
5. What's the title given to the player chosen as the team's leader? ……...
6. A player can score 7 points with a handball. True or False…….
7. There are 8 posts on a football oval. True or False……..
8. All football ovals are the same size. True or False …….

PACIFICwerribee
IT'S WHERE I'M GOING

CDC VICTORIA

WERRIBEE
FOOTBALL CLUB

AT HOME

LEARNING PACK

COMMUNITY · DRIVEN · CARE

CDC VICTORIA PACIFIC werribee
IT'S WHERE I'M GOING